Perimeter of Polygons

testinar.com/t/?c=14

Find the perimeter of each shape.

1)

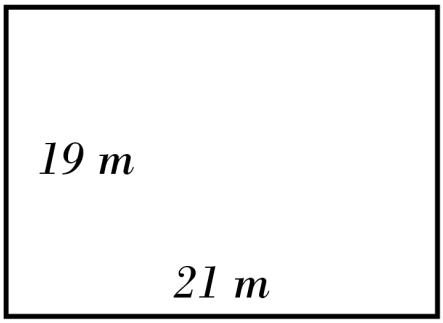

What is the perimeter of the following rectangle?

2)

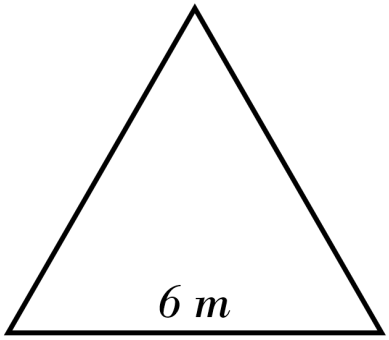

What is the perimeter of the following equilateral triangle?

3)

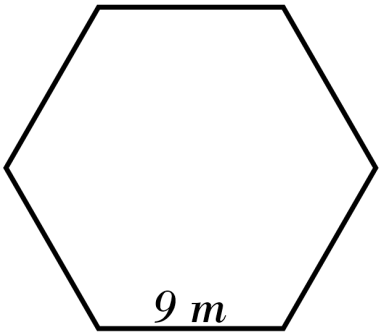

What is the perimeter of the following regular hexagon?

4)

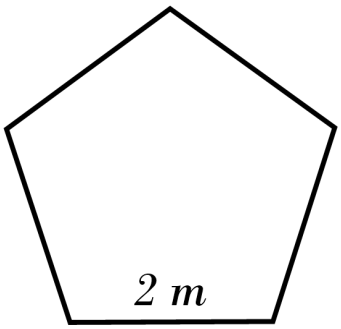

What is the perimeter of the following regular pentagon?

5)

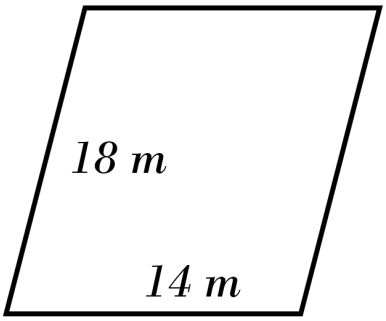

What is the perimeter of the following shape?

6)

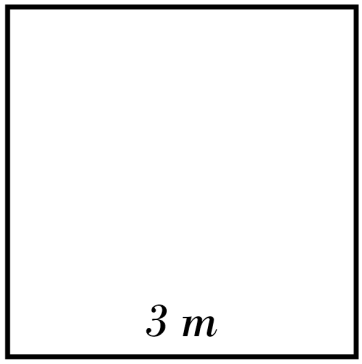

What is the perimeter of the following square?

Answers of Perimeter of Polygons

Find the perimeter of each shape.

1)

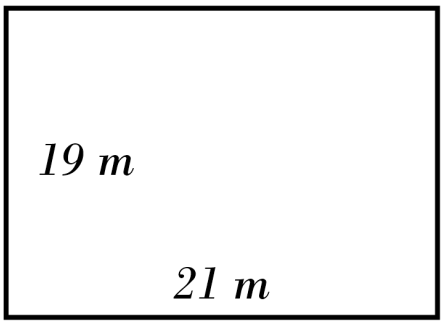

What is the perimeter of the following rectangle? $80\ m$

2)

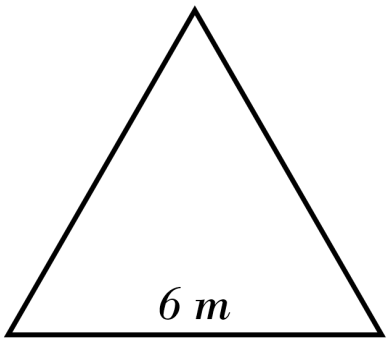

What is the perimeter of the following equilateral triangle? $18\ m$

3)

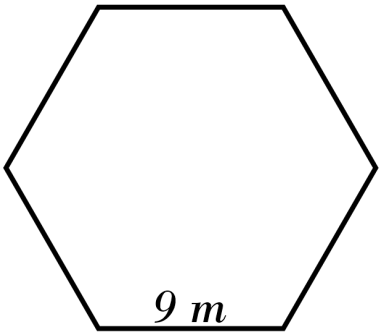

What is the perimeter of the following regular hexagon? $54\ m$

4)

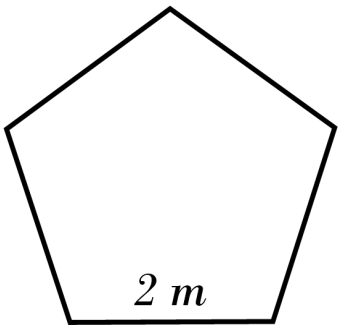

What is the perimeter of the following regular pentagon? $10\ m$

5)

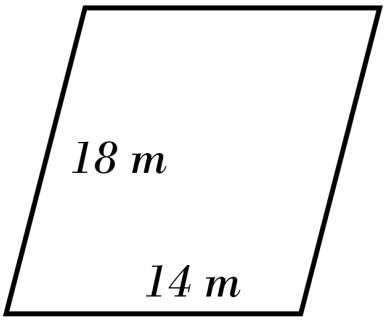

What is the perimeter of the following shape? $64\ m$

6)

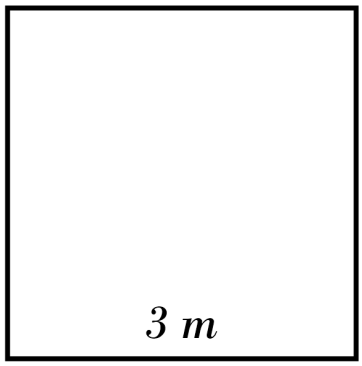

What is the perimeter of the following square? $12\ m$