Name:

Date:

Sketch Each Angle in Standard Position

Draw the angle with the given measure in standard position.

1)

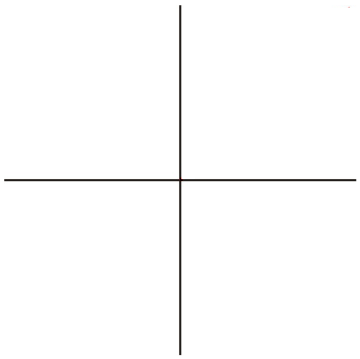

-120°

2)

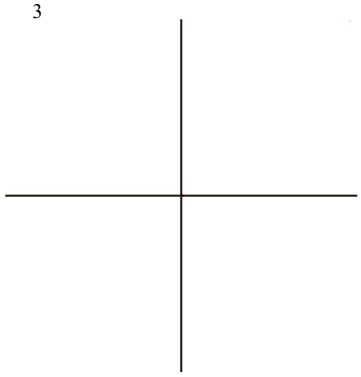

$\frac{-10\pi}{3}$

3)

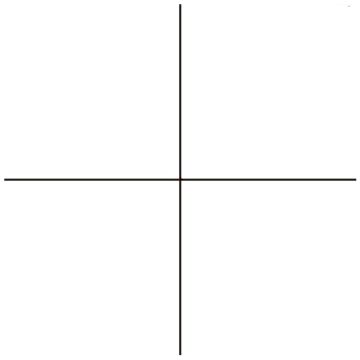

280°

4)

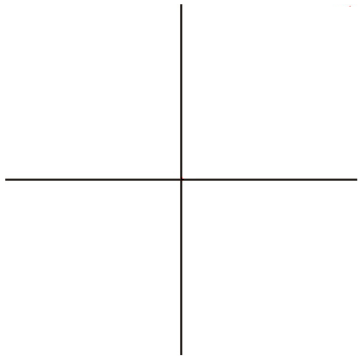

710°

5)

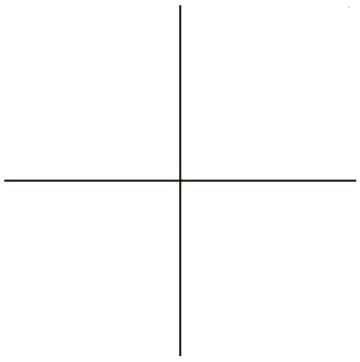

440°

6)

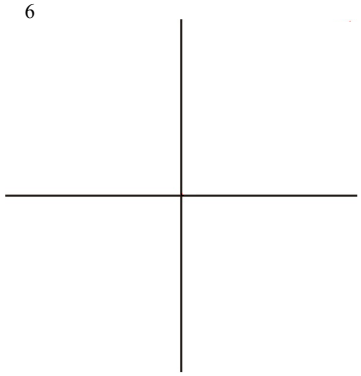

$\frac{11\pi}{6}$

Answer Key - www.testinar.com

Scan me for more PRACTICE

testinar.com/t/?c=21

1)

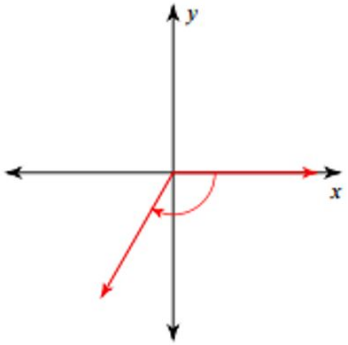

-120°

2)

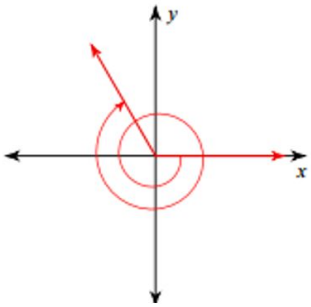

$\frac{-10\pi}{3}$

3)

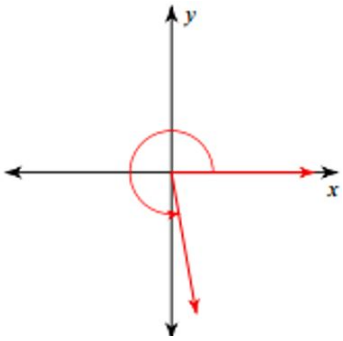

280°

4)

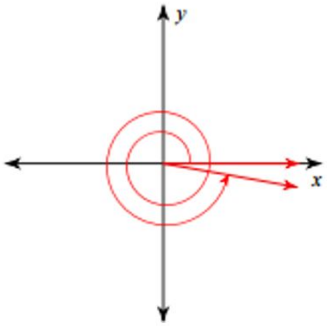

710°

5)

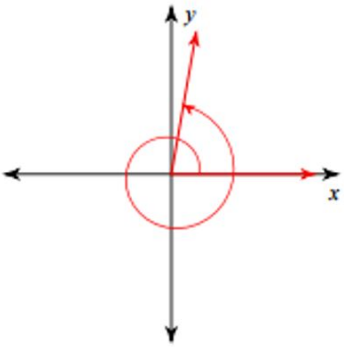

440°

6)

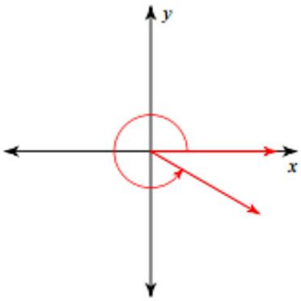

$\frac{11\pi}{6}$