The pie graph or circle Graph

Name:

Date:

Pie graph

1)

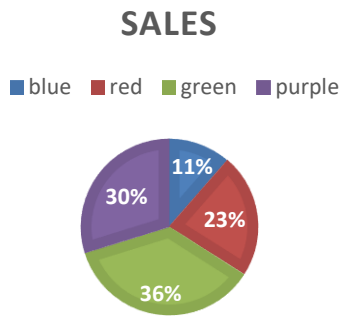

What percentage of pie is Red?

2)

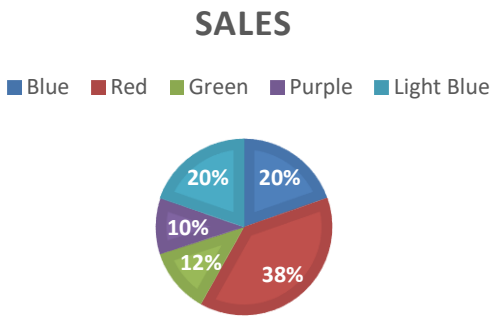

Which color is the most?

3)

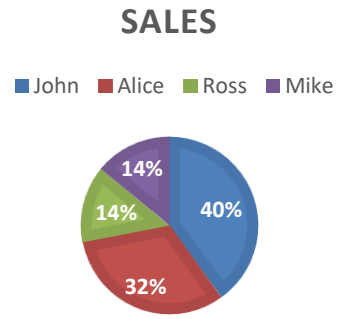

What percent of the people voted for John?

4)

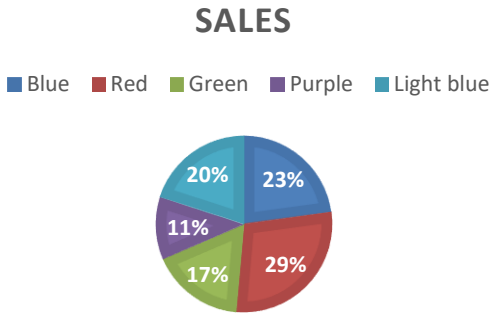

What percentage of pie is Green?

5)

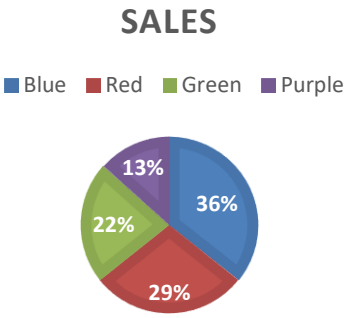

what color is the most?

6)

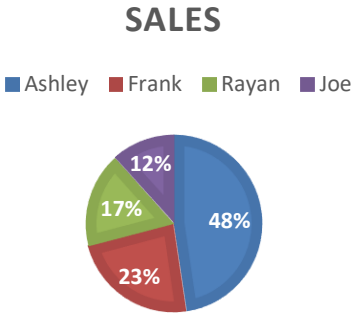

What percent of the people voted for Rayan?

testinar.com/qr2a
QUIZ ?
So Much More Online! Please visit: testinar.com
MORE ?
testinar.com/qr2b

The pie graph or circle Graph

Name:

Date:

Answers

Pie graph

1)

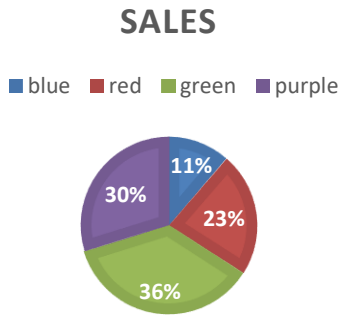

What percentage of pie is Red? 23%

2)

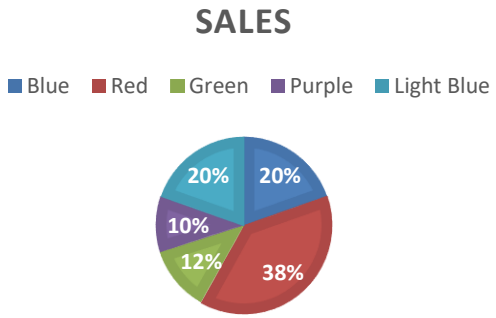

Which color is the most? Red

3)

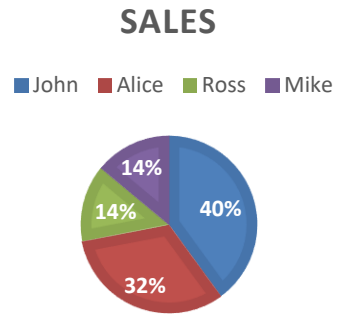

What percent of the people voted for John? 40%

4)

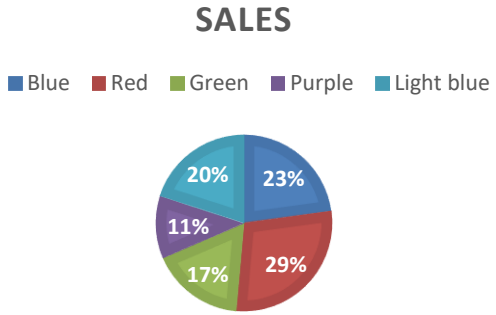

What percentage of pie is Green? 17%

5)

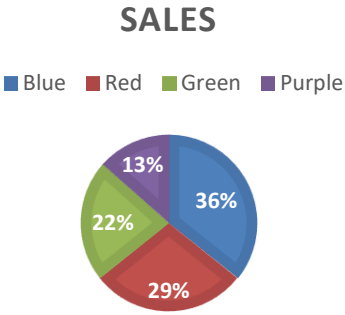

what color is the most ? Blue

6)

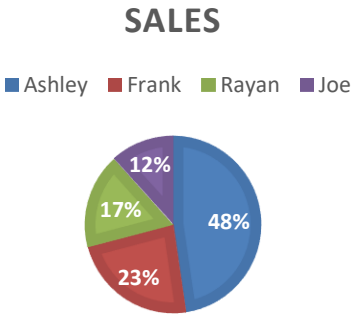

What percent of the people voted for Rayan? 17%

testinar.com/qr2a
QUIZ ?
So Much More Online! Please visit: testinar.com
MORE ?
testinar.com/qr2b